Name : _____ Score : _____

Teacher : _____ Date : _____

Find the Prime Factors of the Numbers

1)

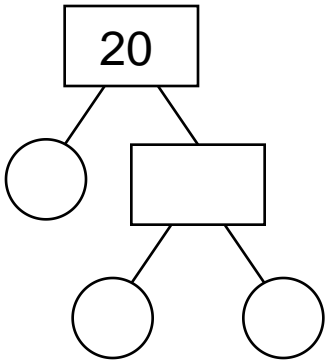

Prime Factors

_ x _ x _ = 20

2)

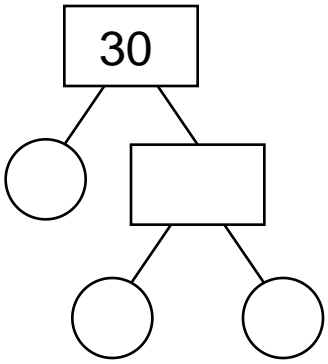

Prime Factors

_ x _ x _ = 30

3)

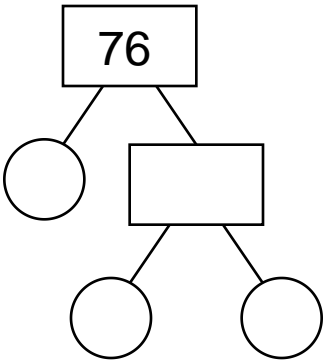

Prime Factors

_ x _ x _ = 76

4)

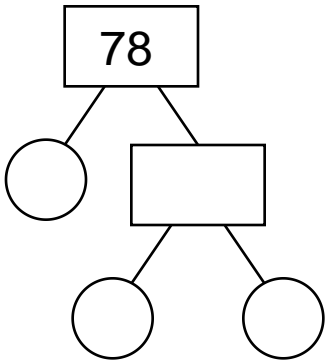

Prime Factors

_ x _ x _ = 78

5)

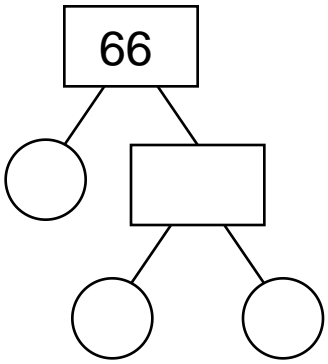

Prime Factors

_ x _ x _ = 66

6)

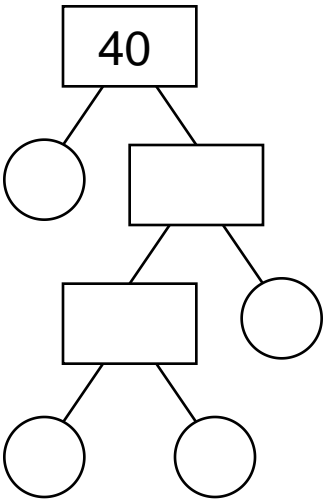

Prime Factors

_ x _ x _ x _ = 40

Math-Aids.Com